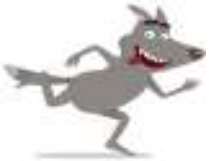

What time is it Mr Wolf?

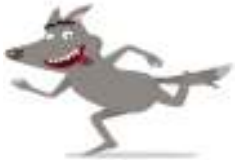

Draw the hands on the clocks for Mr Wolf.

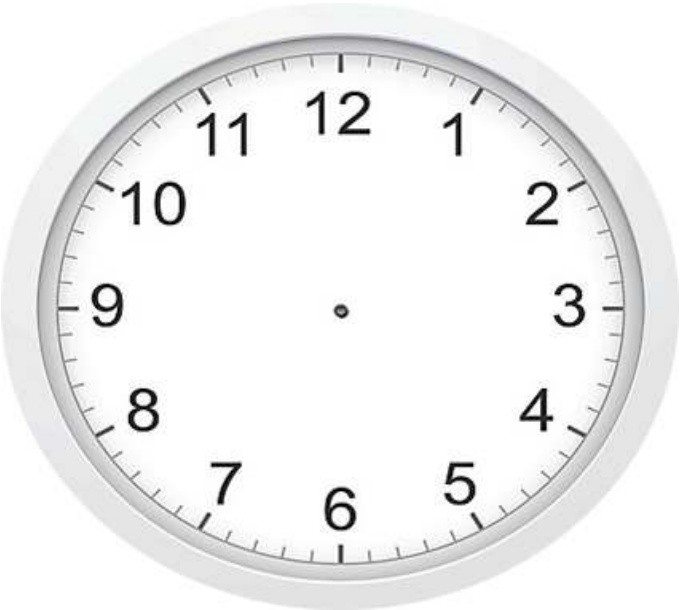

5 o'clock

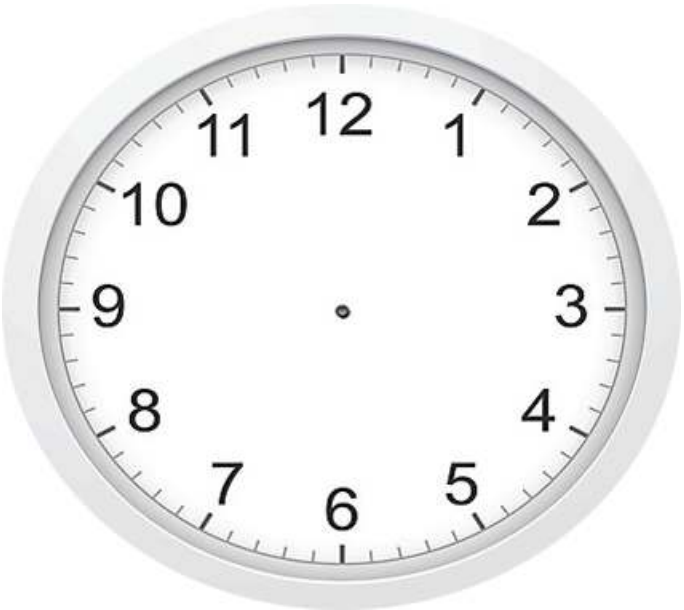

quarter past 6

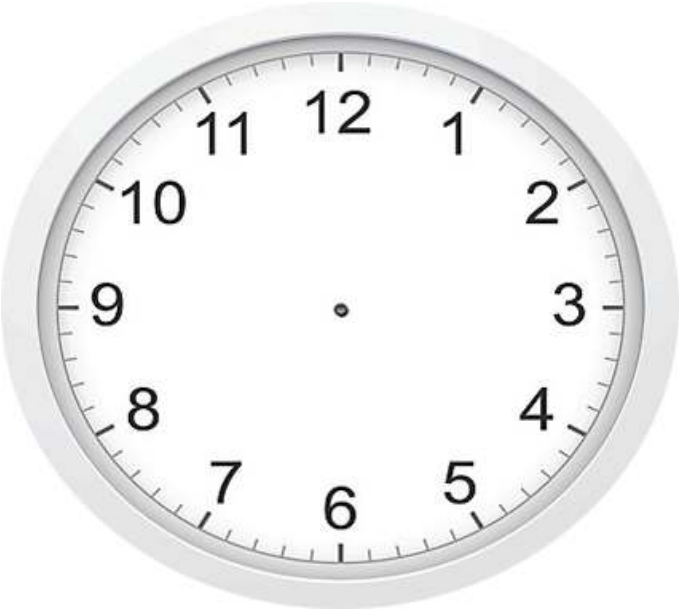

quarter to 4

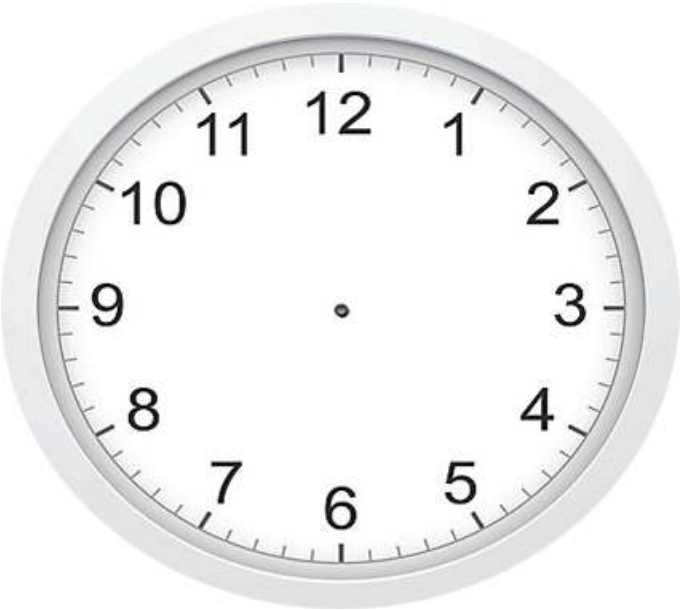

half past 1

For more fantastic resources visit us at www.purplemash.com or follow us on Social Media
Twitter: @2simplesoftware and Facebook: https//www.facebook.com/2Simpleuk/

Draw the right times on the clocks for Mr Wolf.

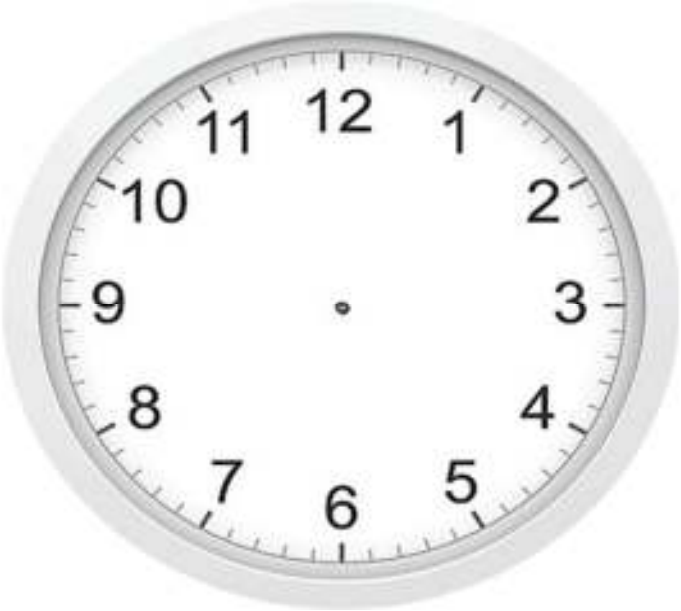

11 o' clock

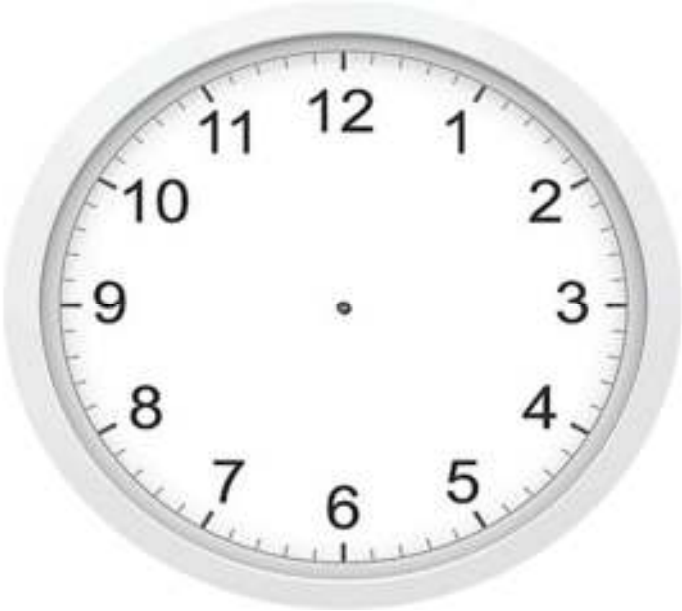

quarter past 2

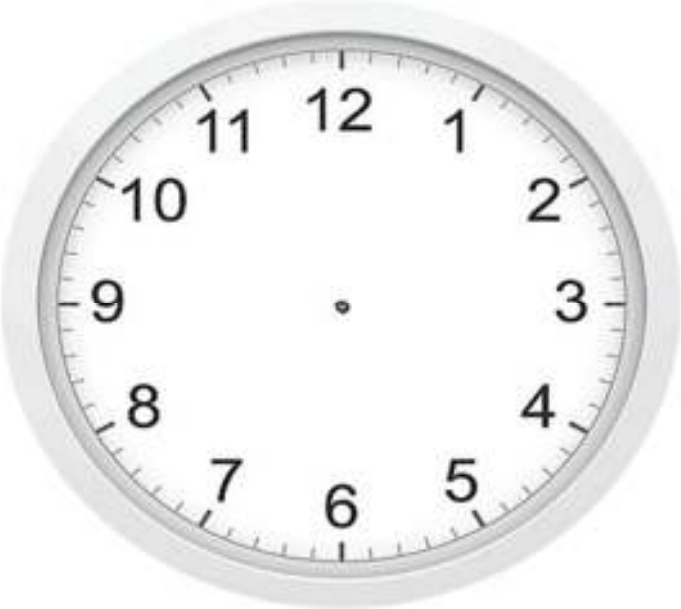

quarter to 2

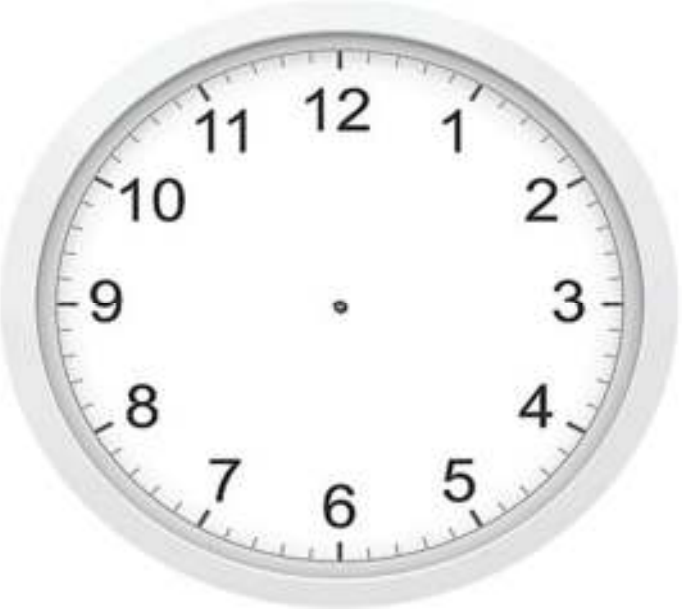

half past 12

For more fantastic resources visit us at www.purplemash.com or follow us on Social Media
Twitter: @2simplesoftware and Facebook: https//www.facebook.com/2Simpleuk/