LO: To be able to interpret a tally chart.

Bird	Tally	Number of Birds
Robin 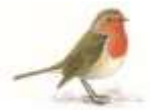	𝍸	5
Magpie 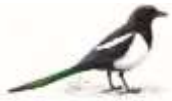	III	3
Woodpigeon 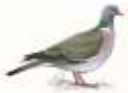	𝍸 II	7
Blackbird 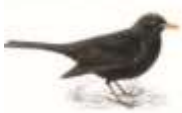	𝍸 𝍸 II	12
Blue tit 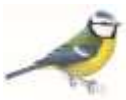	II	2
Starling 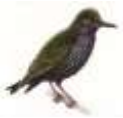	III	3

1. Which bird was seen the most amount of times?
2. Which bird was seen the least amount of times?
3. Which two birds were seen the same amount of times?
4. How many blackbirds and robins were seen altogether?
5. How many more starlings were seen than blue tits?
6. How many birds were seen altogether?