LO: To be able to interpret a pictogram.

Bird	Picture	Number of Birds
Robin	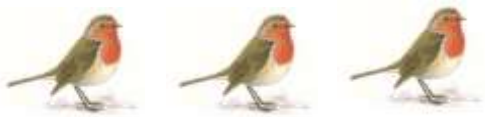	3
Magpie	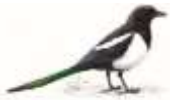	1
Woodpigeon	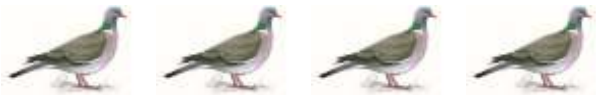	4
Blackbird	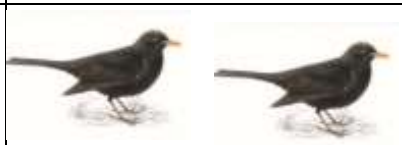	2
Blue tit	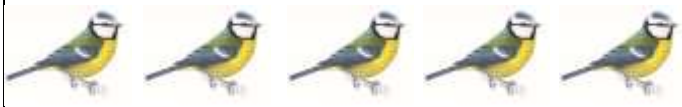	5
Starling	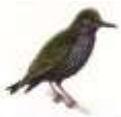	1

1. Which bird was seen the most amount of times?
2. Which birds were seen the least amount of times?
3. Which two birds were seen the same amount of times?
4. How many blue tits and magpies were seen altogether?
5. How many more blackbirds were seen than starlings?
6. How many birds were seen altogether?